Reversible and irreversible changes

Name.....

Look at each of the changes pictured below. Fill in the blanks to say whether the changes are reversible or irreversible. For the reversible changes, draw in a second arrow below the first and pointing in the opposite direction.

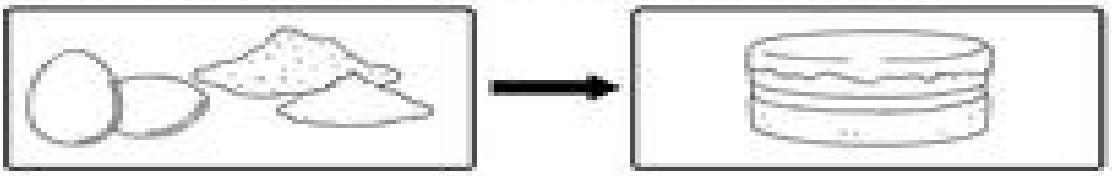

Baking a cake is ..... change.

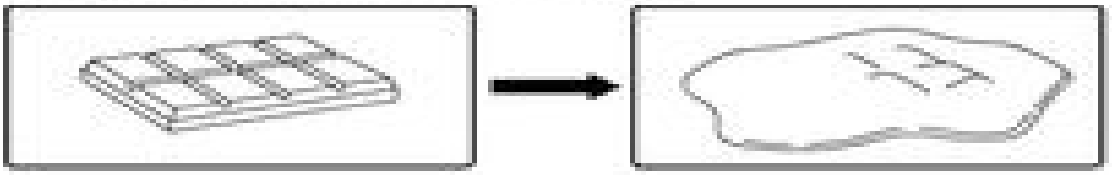

Melting chocolate is ..... change.

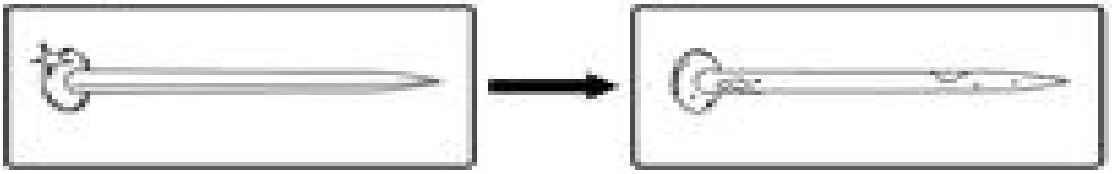

A nail rusting is ..... change.

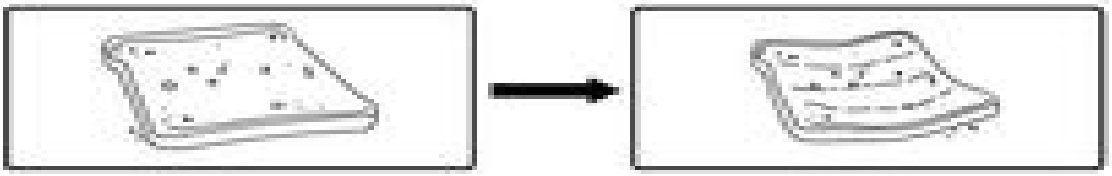

Toasting bread is .....change.