Name_____ Date_____

Subract:

4 − 2 =	____	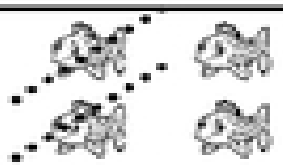
7 − 3 =	____	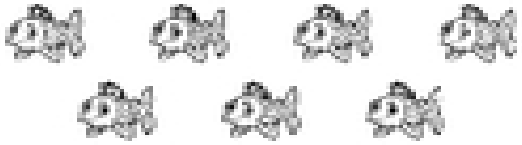
6 − 2 =	____	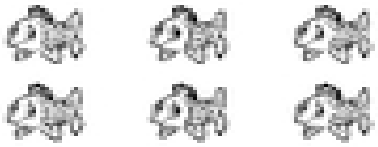
5 − 3 =	____	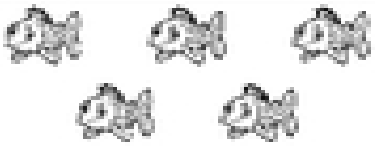
8 − 1 =	____	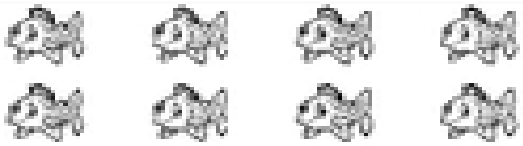
9 − 3 =	____	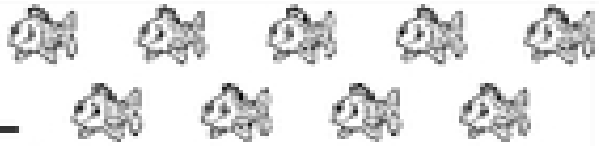

Copyright 2010 abcteach.com