Student Name: _____ **Score:**

Vertex and Sides Formed by Angles

Name the vertex and sides formed by the angles:

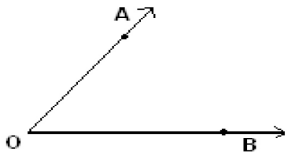 Vertex: _____ Sides: _____	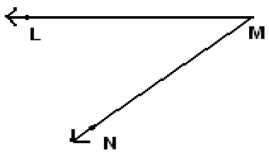 Vertex: _____ Sides: _____
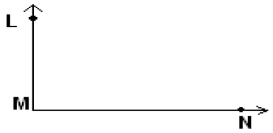 Vertex: _____ Sides: _____	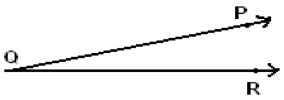 Vertex: _____ Sides: _____
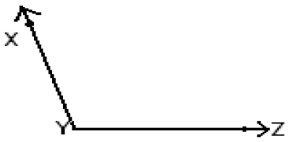 Vertex: _____ Sides: _____	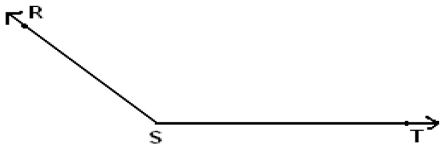 Vertex: _____ Sides: _____
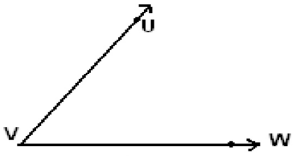 Vertex: _____ Sides: _____	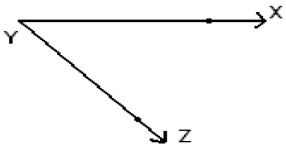 Vertex: _____ Sides: _____