1. Here are 4 equations of quadratic functions and 4 sketches of the graphs of quadratic functions.

A. $y = x^2 - 6x + 8$	B. $y = (x-6)(x+8)$	C. $y = (x-6)^2 + 8$	D. $y = -(x+8)(x-6)$

1. 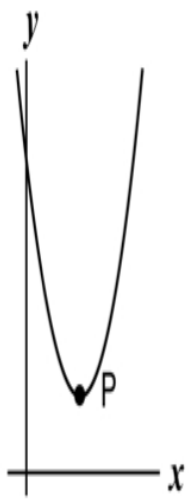	2. 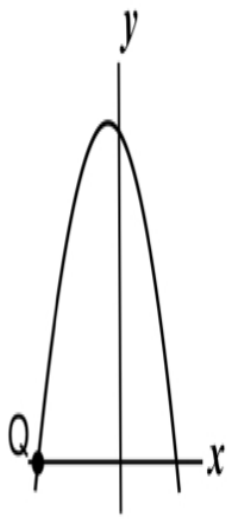	3. 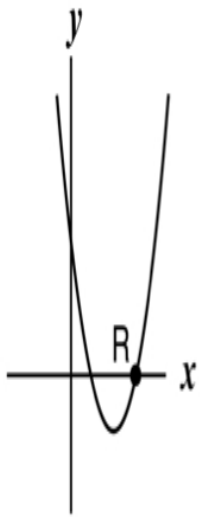	4. 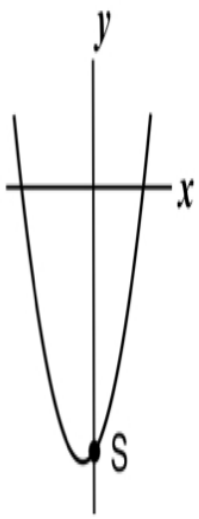

a. Match the equation to its graph and explain your decision.

Equation A ***matches*** Graph ....., because