Name : _____ Score : _____

Teacher : _____ Date : _____

Identify the Type For Each Regular Polygon.

1) 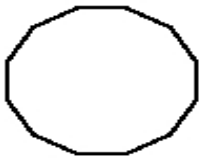

Type: _____

2) 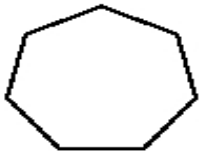

Type: _____

3) 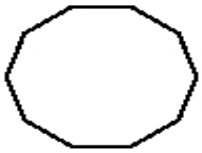

Type: _____

4) 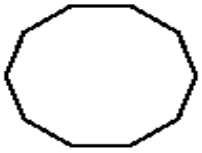

Type: _____

5) 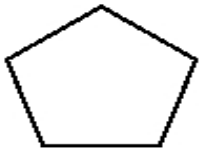

Type: _____

6) 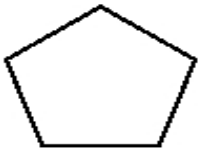

Type: _____

7) 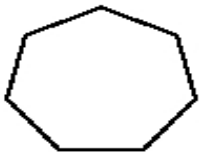

Type: _____

8) 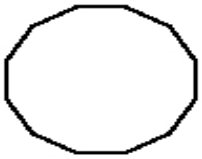

Type: _____

9) 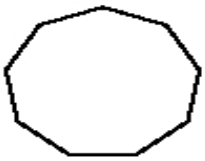

Type: _____

10) 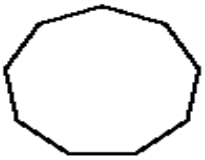

Type: _____

11) 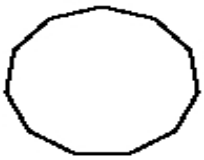

Type: _____

12) 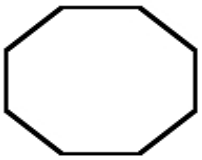

Type: _____

Math-Aids.Com