math mountains

I can write equations from a math mountain.

Directions: Write all the equations for each math mountain. Draw squiggle lines under the partners.

☐ ☐ ☐ ___ + ___ = ___ ___ + ___ = ___ ___ - ___ = ___ ___ - ___ = ___	☐ ☐ ☐ ___ + ___ = ___ ___ + ___ = ___ ___ - ___ = ___ ___ - ___ = ___
☐ ☐ ☐ ___ + ___ = ___ ___ + ___ = ___ ___ - ___ = ___ ___ - ___ = ___	☐ ☐ ☐ ___ + ___ = ___ ___ + ___ = ___ ___ - ___ = ___ ___ - ___ = ___
☐ ☐ ☐ ___ + ___ = ___ ___ + ___ = ___ ___ - ___ = ___ ___ - ___ = ___	☐ ☐ ☐ ___ + ___ = ___ ___ + ___ = ___ ___ - ___ = ___ ___ - ___ = ___