Name _____ Date _____

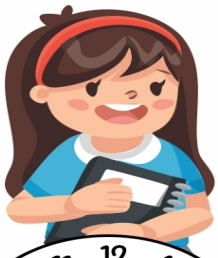

TELLING TIME

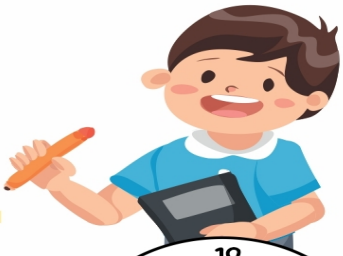

5 Minute Intervals

Write the time below each clock.

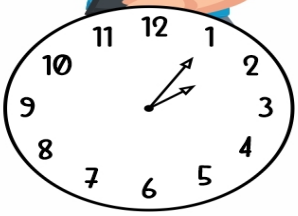

It's

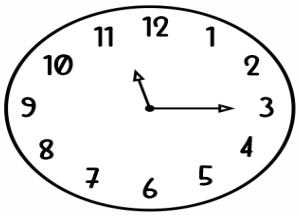

It's

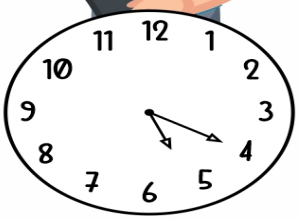

It's

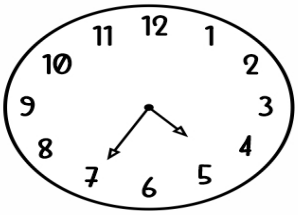

It's

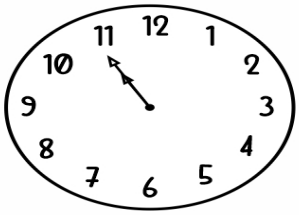

It's

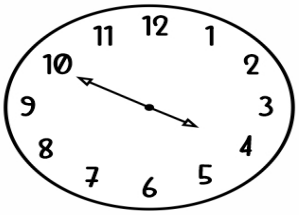

It's

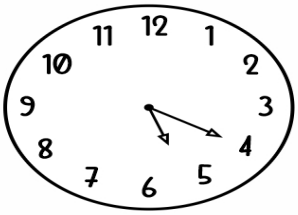

It's

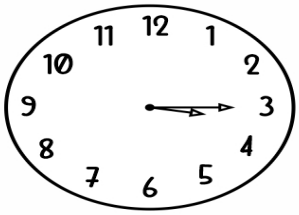

It's

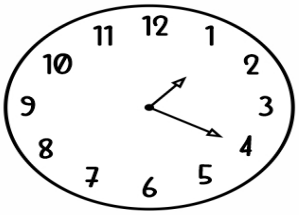

It's