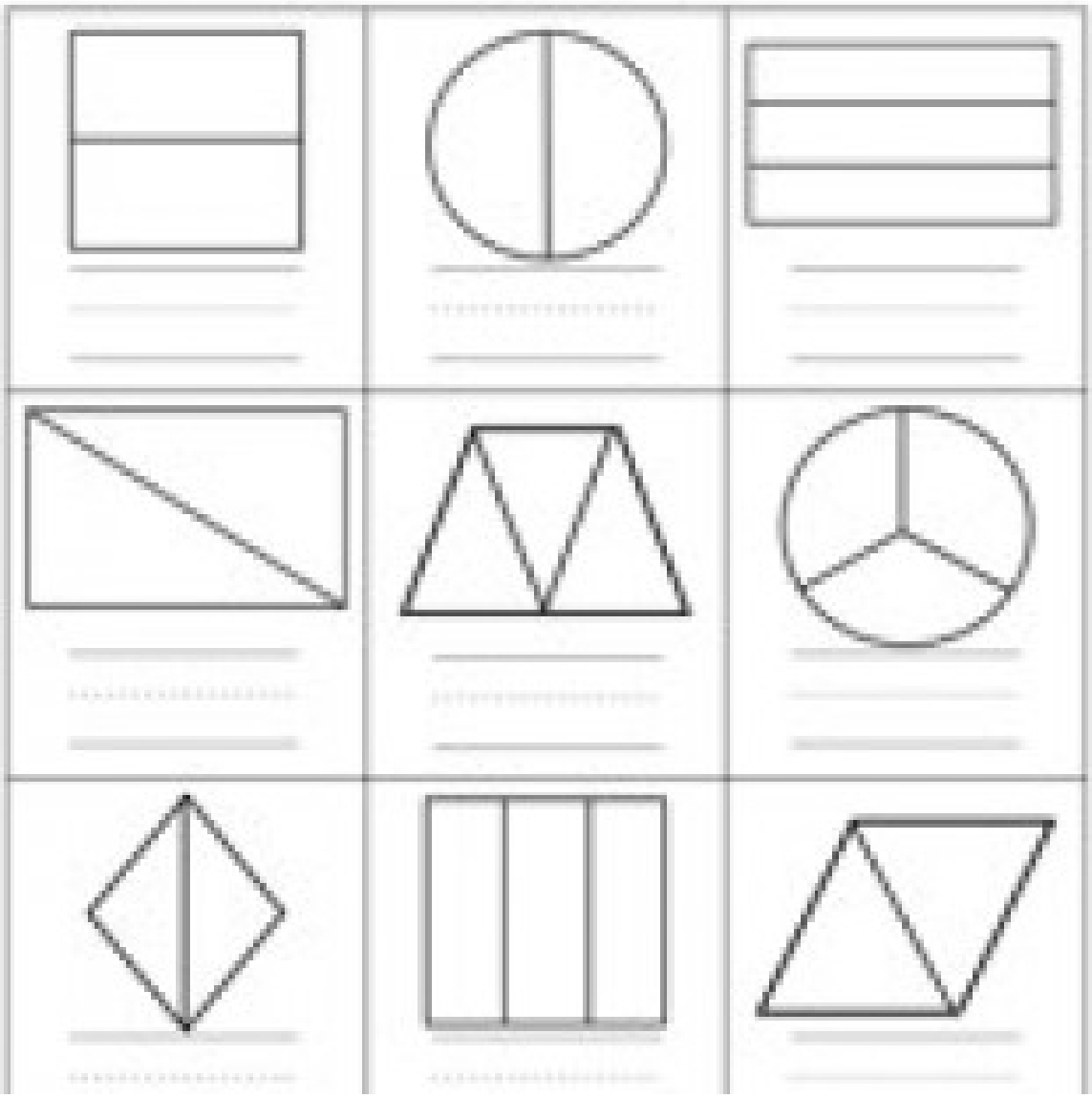

Directions: Write the word **halves** or **thirds** under each picture to tell if the shape is split into halves or thirds.