Name : _____ Score : _____

Teacher : _____ Date : _____

Sketch and Write the Equation For Each Line

1) 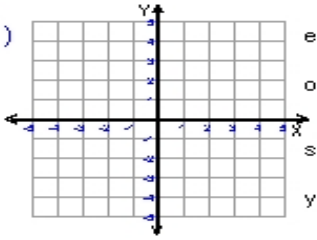

equation _____

ordererd pair = (-1,3)

slope (m) = _____

y-intercept = - 3

2) 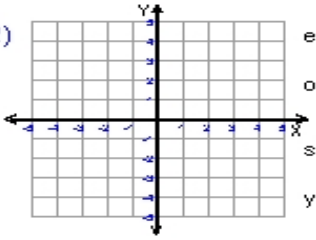

equation _____

ordererd pair = (3,-4)

slope (m) = _____

y-intercept = - 2

3) 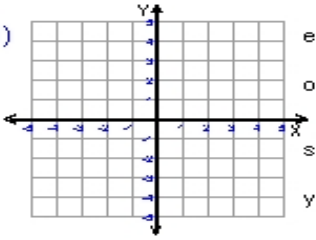

equation _____

ordererd pair = (-4,-1)

slope (m) = _____

y-intercept = 3

4) 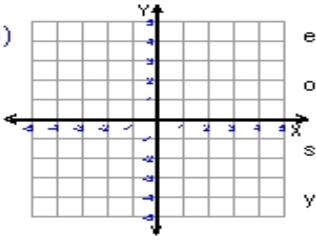

equation _____

ordererd pair = (-4,-3)

slope (m) = _____

y-intercept = 3

5) 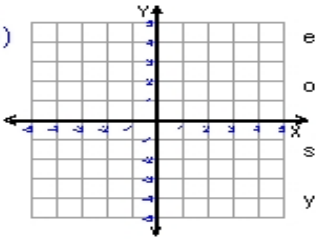

equation _____

ordererd pair = (3,0)

slope (m) = _____

y-intercept = 3

6) 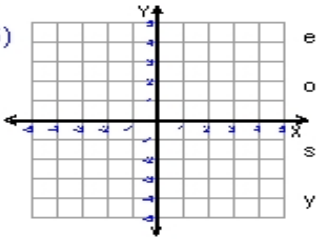

equation _____

ordererd pair = (3,-3)

slope (m) = _____

y-intercept = - 4

7) 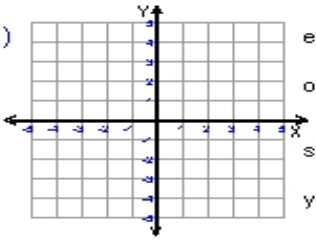

equation _____

ordererd pair = (-4,2)

slope (m) = _____

y-intercept = 4

8) 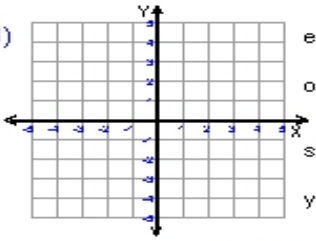

equation _____

ordererd pair = (3,-3)

slope (m) = _____

y-intercept = 1

Math-Aids.Com