Missing Addends

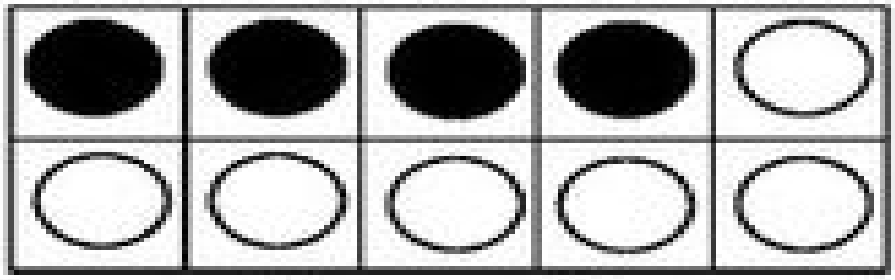

4 + ___ = 10

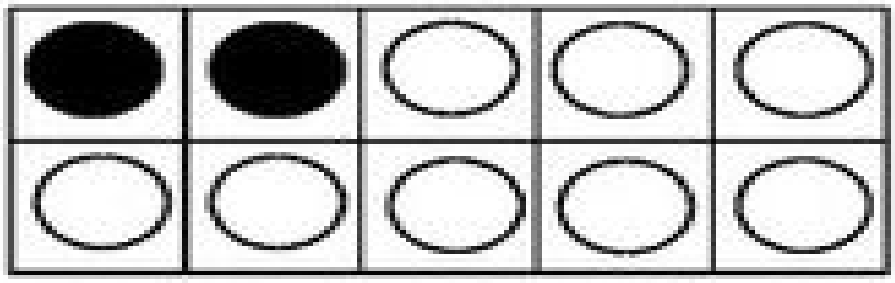

2 + ___ = 10

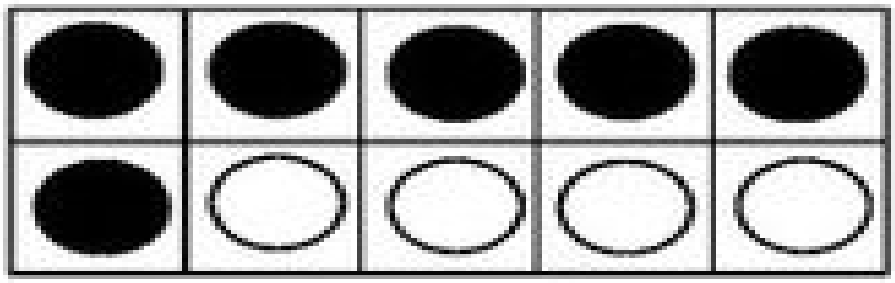

6 + ___ = 10