Name _____

Chord Arcs	Tangent Arcs
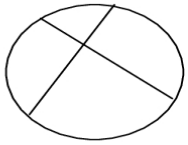	remember that b+a = 360!!! 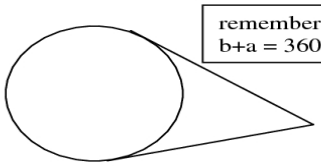
Secant Arcs	**Secant-Tangent Arcs**
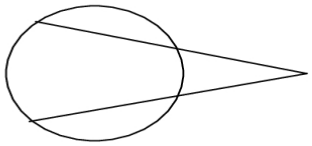	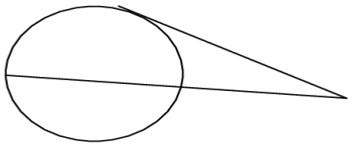
Chord Segments	**Tangent-Secant Angles on Circle**
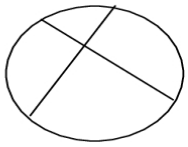	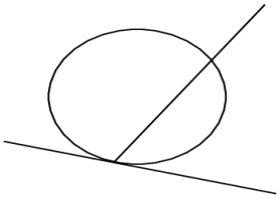 /2
Secant Segments	**Secant-Tangent Segments**
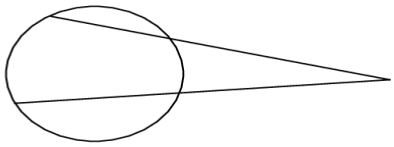	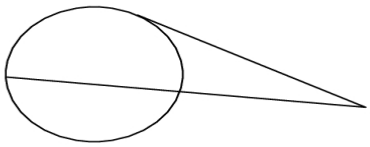