# Equivalent Fractions On A Number Line

Name: _____ Date: _____

**Directions**: For each problem, plot the fraction on the number line next to it. Then, decide if the two fractions given are equivalent. Fill in each blank with "equivalent" or "not equivalent."

1. $\frac{1}{2}$

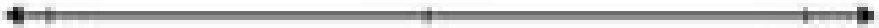


$\frac{2}{4}$

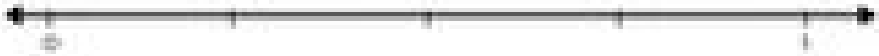


The fractions one-half and two-fourths are _____.

2. $\frac{3}{4}$

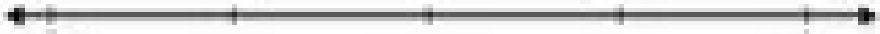


$\frac{5}{8}$

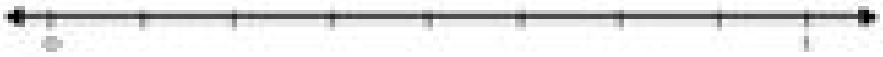


The fractions three-fourths and five-eighths are _____.

3. $\frac{1}{3}$

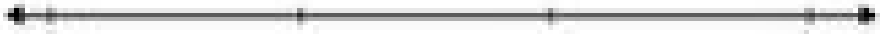


$\frac{2}{6}$

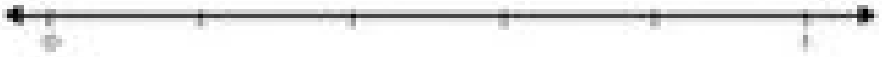


The fractions one-third and two-fifths are _____.

4. $\frac{2}{3}$

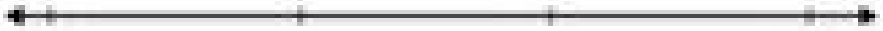


$\frac{4}{6}$

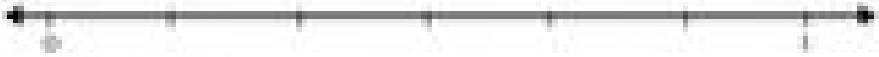


The fractions two-thirds and four-sixths are _____.