NAME _____

WHAT'S MISSING?

Directions: Look at the number above the domino. How many more "pips" are needed on the domino to get to that number? Draw and show.

6	2	7
●●● |	● |	●● ●● |

5	4	9
● |	●● |	●● ● ●● |

8	3	7
●●● ●●● |	●●● |	●● |

Proactive counting to 100s.

Can you count by 1's?
Can you country by 5's?
Can you country by 10's?