Name: _____ Date: _____

Elapsed Time Clock Worksheets

Work out the elapsed time between the times on the two clocks

Start Time	End Time	Elapsed Time
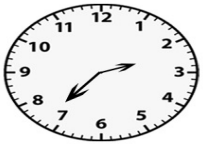	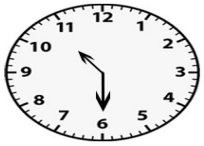	
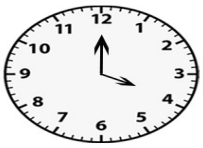	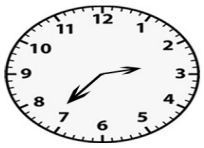	
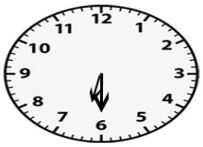	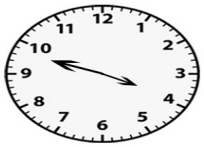	
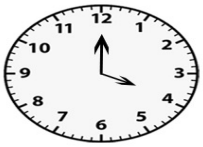	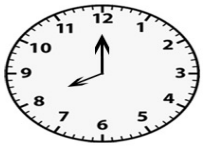	
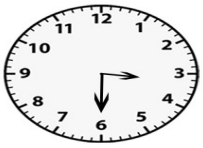	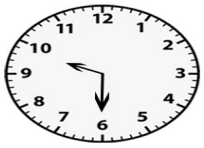	