Name _____

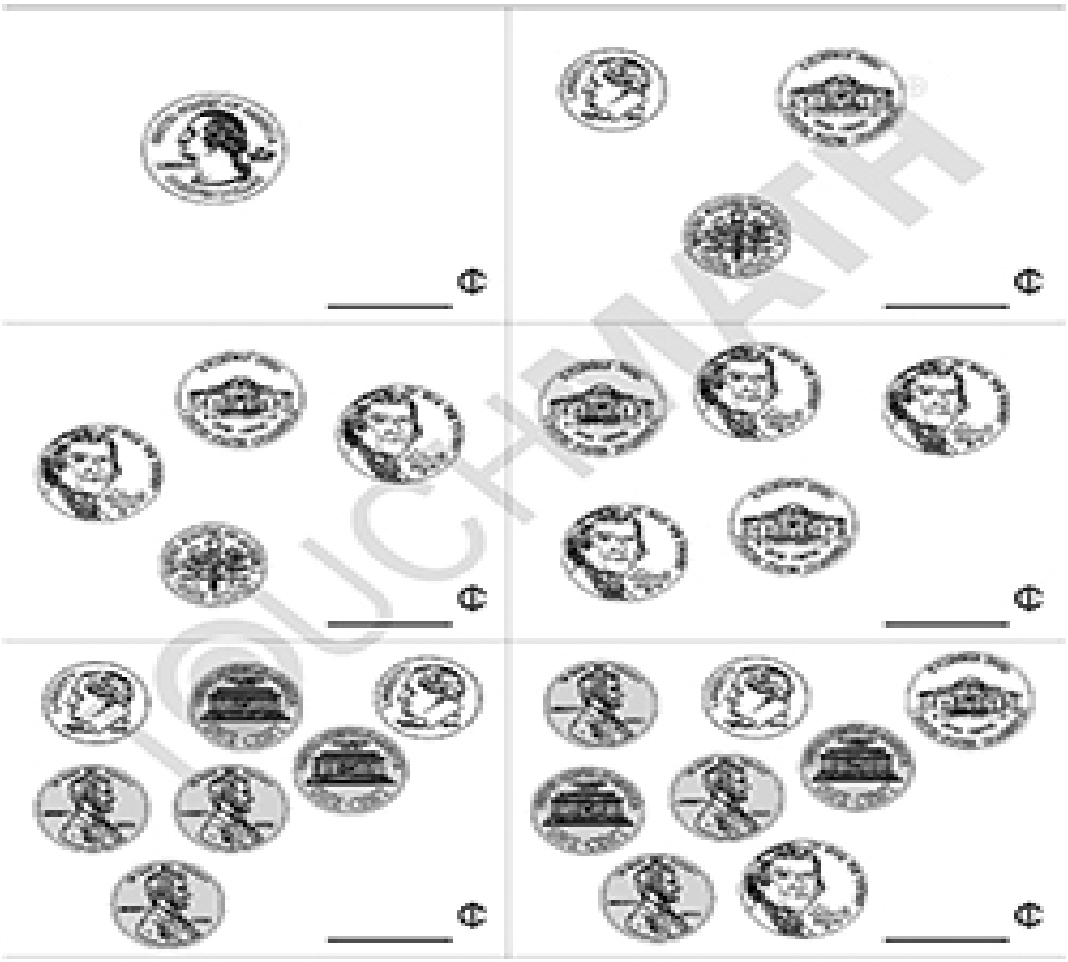

Directions: Write the total value of the coins in each box. Begin counting with the coin of the highest value.

TOUCHMATH®