K.MD.B.3 Name:

Spring Graphing

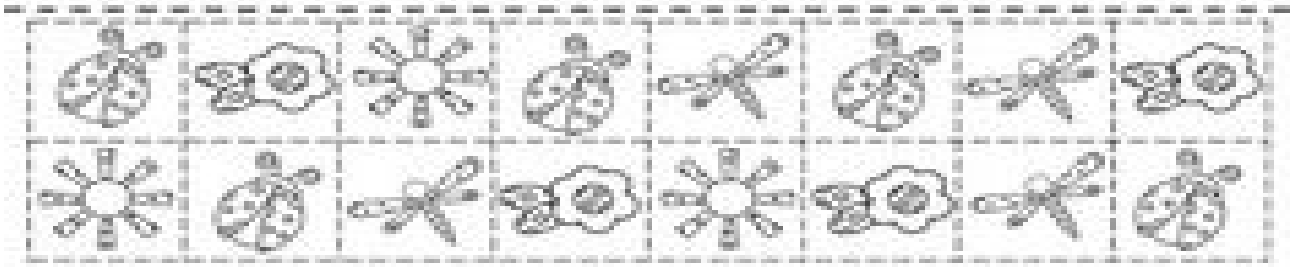

Cut and sort spring objects. Complete the sentences.

There are more _____ than any other object.

There are the same number of _____ as

_____.