Name _____

More, Less or Equal Worksheet

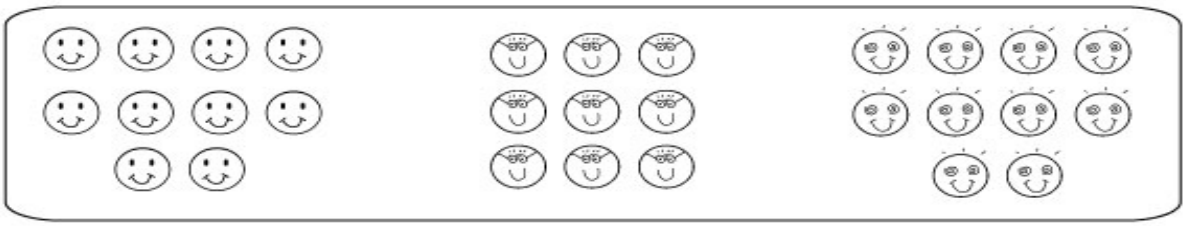

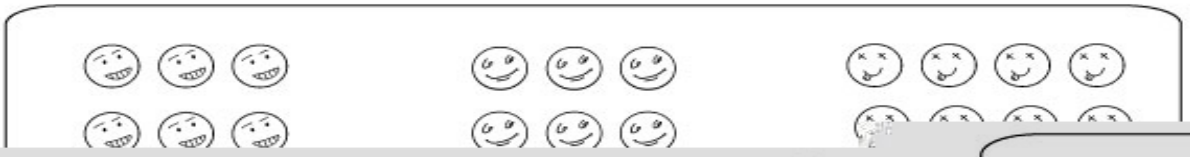

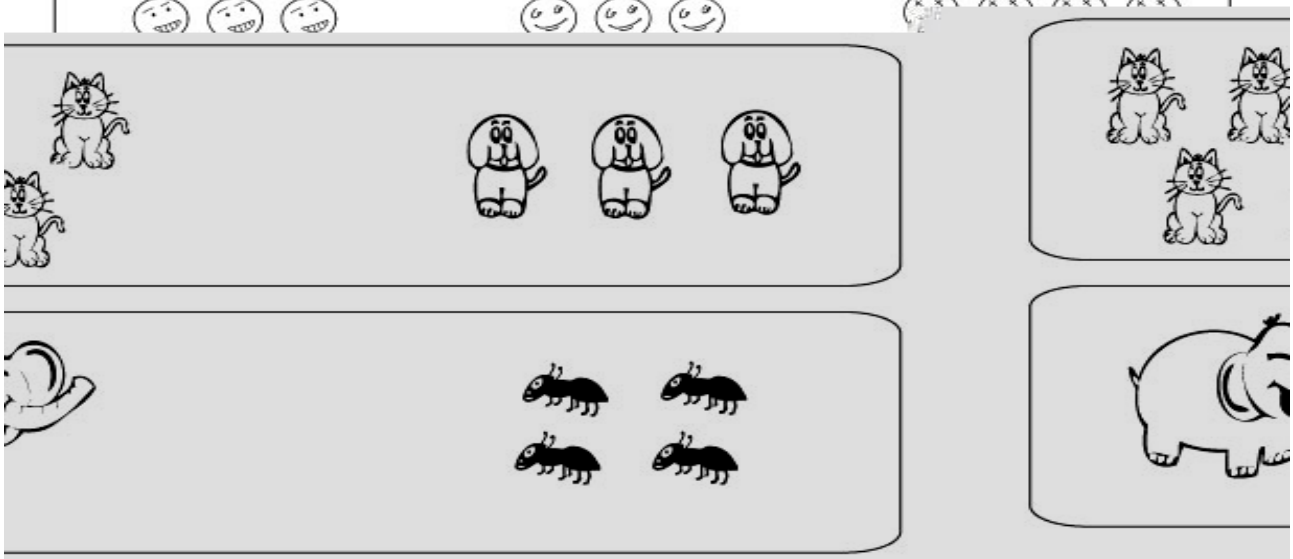

Directions: In each box, circle the two groups that have equal amounts.