K.OA.A.4 Name:

Make 10 with Cool Cat!

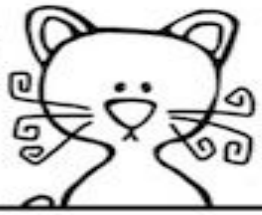

Count how many more to make 10.
Write the number to make 10.

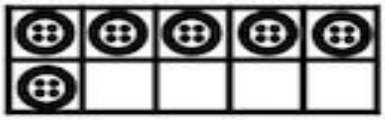

6 + ☐ = 10

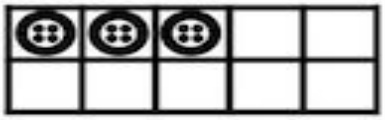

3 + ☐ = 10

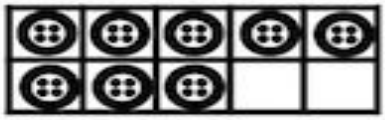

8 + ☐ = 10

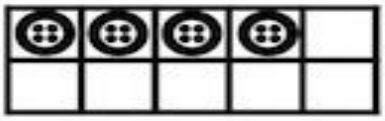

4 + ☐ = 10

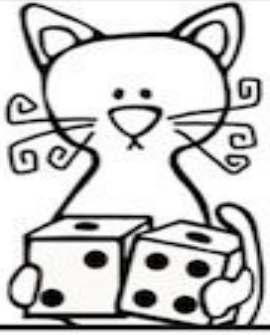

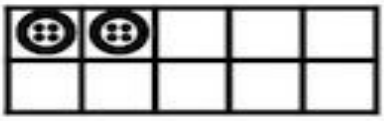

2 + ☐ = 10

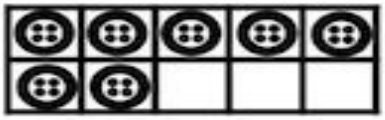

7 + ☐ = 10

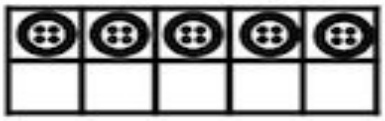

5 + ☐ = 10

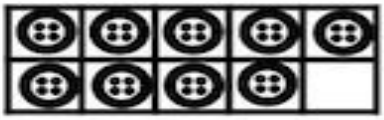

9 + ☐ = 10