Name_____Date_____

Add Them Up!

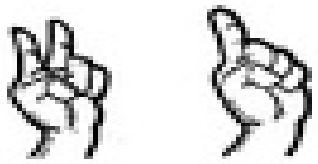

_____ + _____ = _____

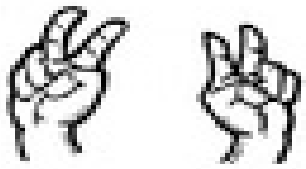

_____ + _____ = _____

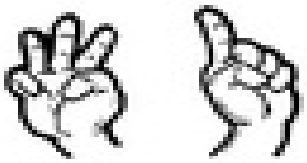

_____ + _____ = _____

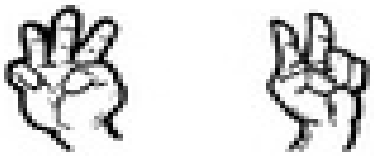

_____ + _____ = _____

2+2= _____

4+1= _____

CDAJ