Name: _____

Spin the spinner. Add that number to 10. Fill in the ten's frame and write the equation to match your number.

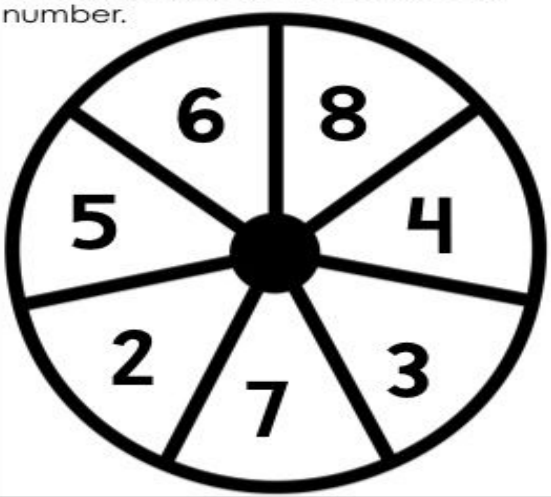

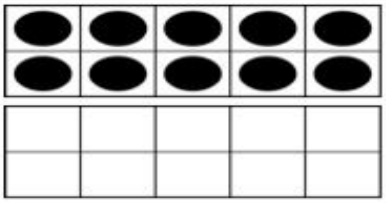

10+ _____ = _____

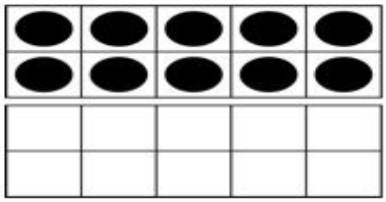

10+ _____ = _____

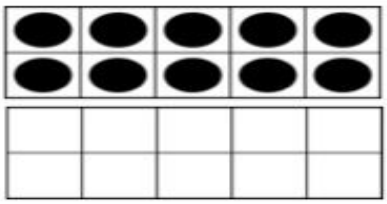

10+ _____ = _____

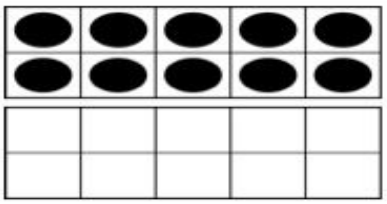

10+ _____ = _____

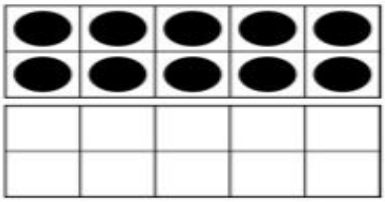

10+ _____ = _____

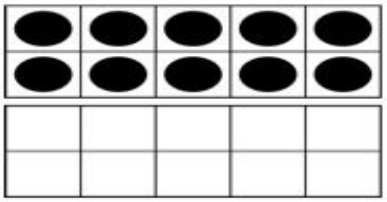

10+ _____ = _____