






Count & Match

Name: _____

Count each set of coins and draw a line to the correct answer.

	<u>82¢</u>
	<u>91¢</u>
	<u>75¢</u>
	<u>34¢</u>
	<u>63¢</u>

A line is drawn from the bottom-left dot of the first coin set to the top-right dot of the 91¢ answer box.