K.MD.A.1 Name:

Easter Measurement

Measure the height or width of the Easter objects. Write how many units for each object.

A 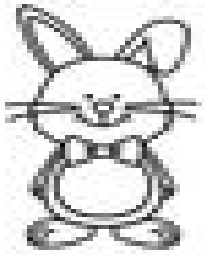 ____ units	B 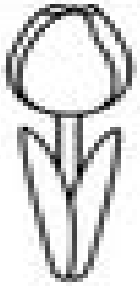 ____ units	C 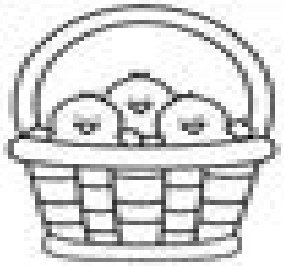 ____ units
D 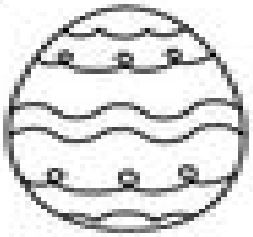 ____ units	E 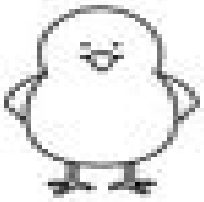 ____ units	F 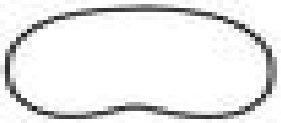 ____ units

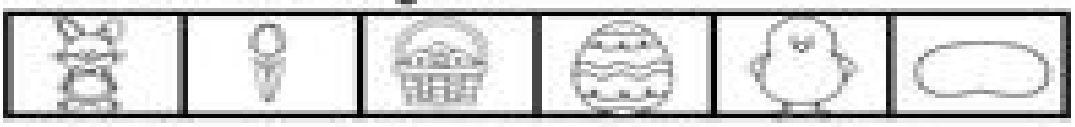

Color the tallest object:

Color the widest object:

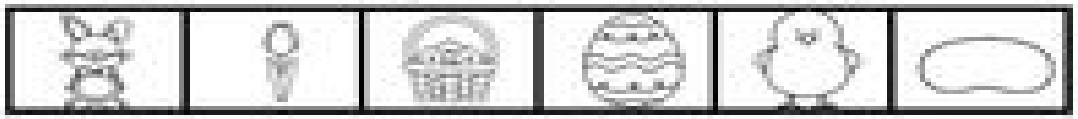