Name _____

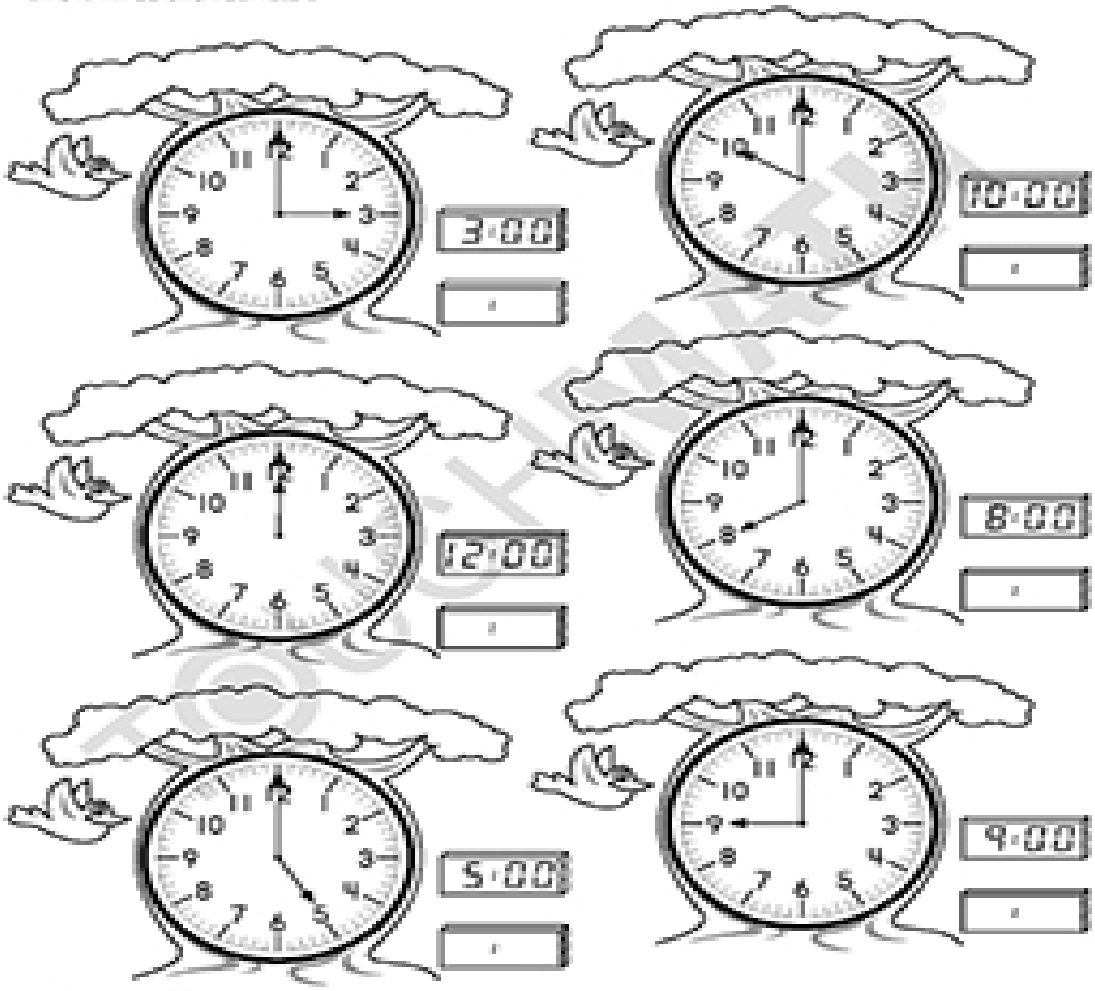

Directions: The digital time is shown for each analog clock below. In the second digital clock, write what time it will be one hour later.

© TouchMath Upper Grades Activity Sheets
www.touchmath.com