Name _____

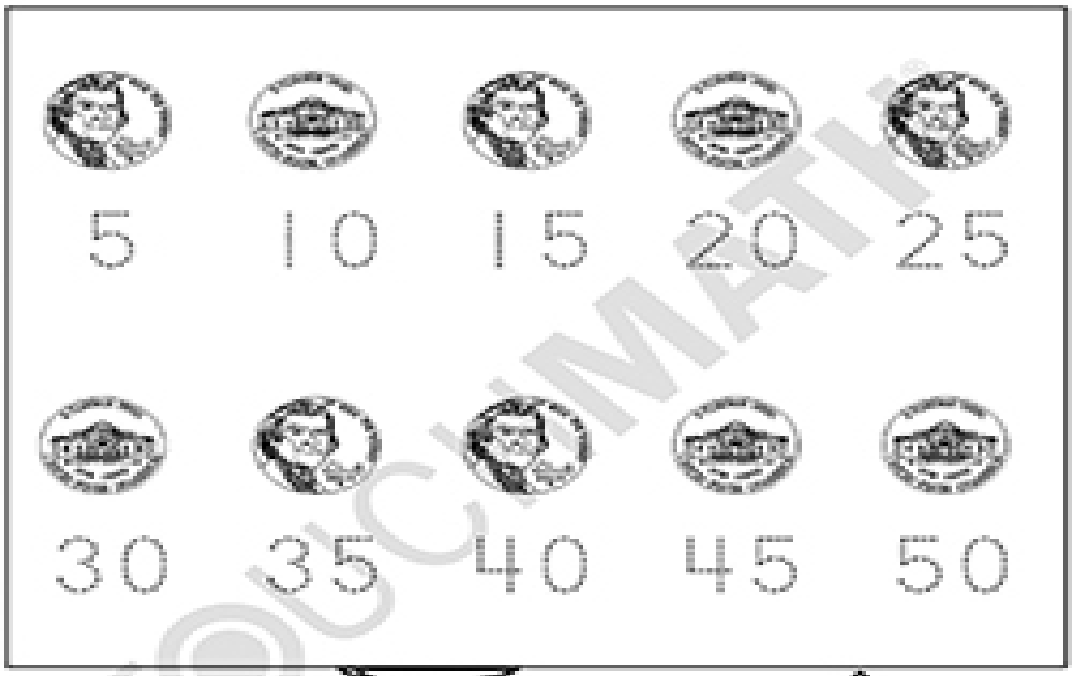

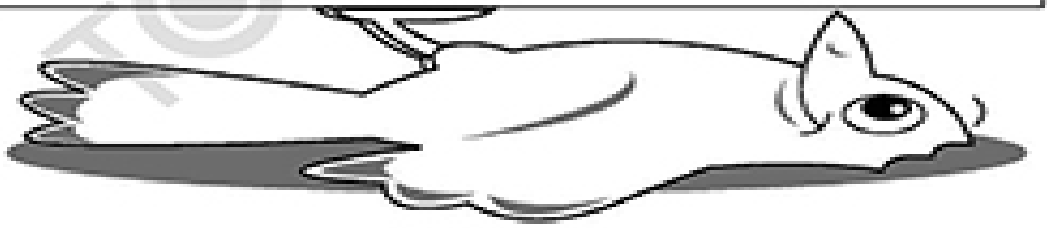

Directions: Count by five to find the value of nickels. Trace the numbers below the nickels as you count by five.

TOUCHMATH