How Many?

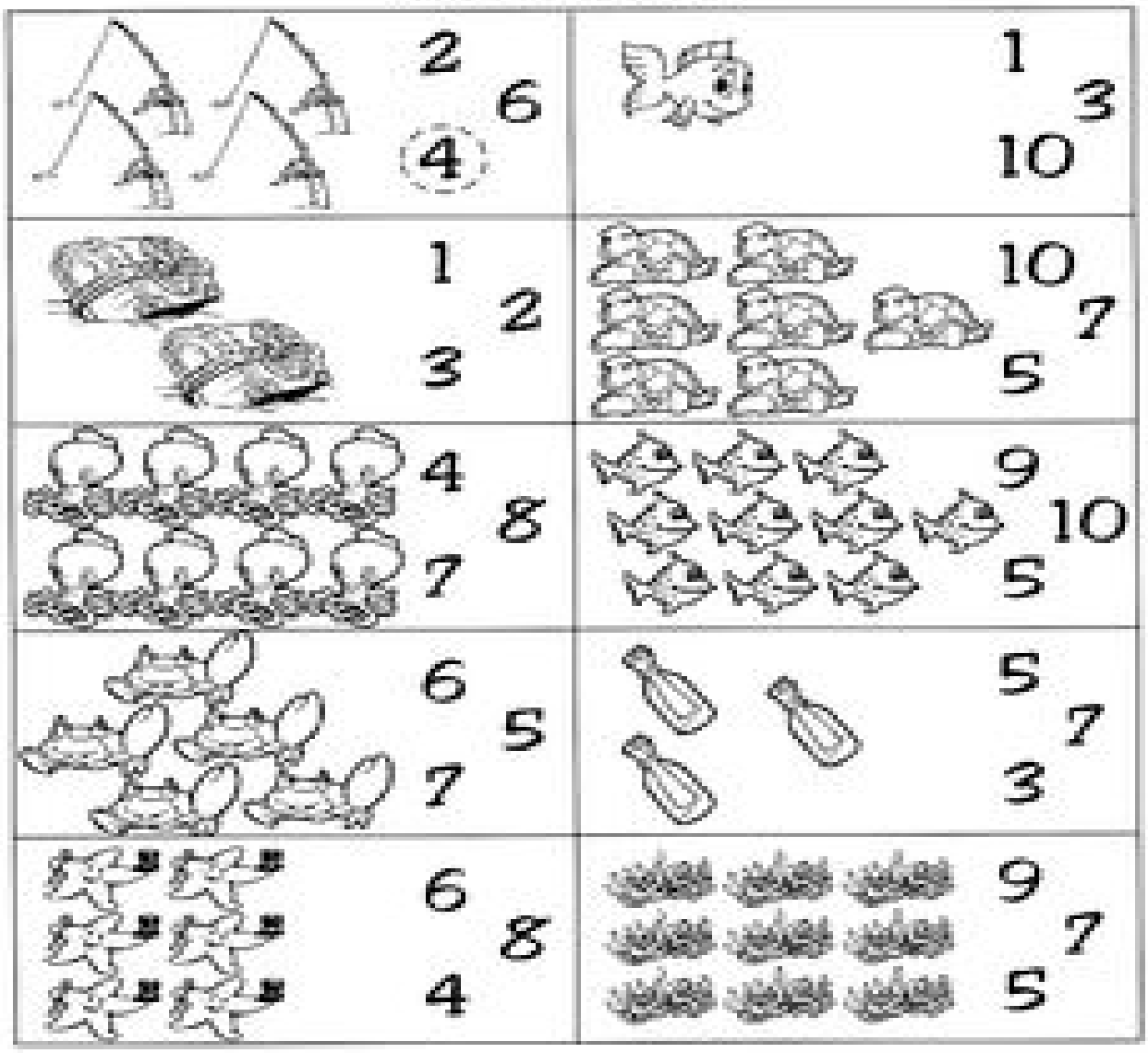

Circle the correct answer.