Math: Measuring Angles

Name _____ Date _____

Geometry: Measuring Angles 1

Use a protractor or angle ruler to measure the angles. Write the answer in the blank.

1. 40°

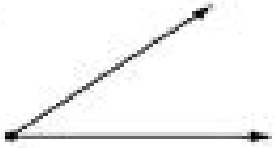

2. _____

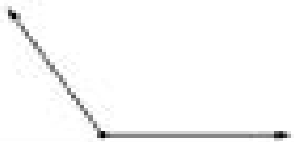

3. _____

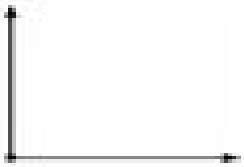

4. _____

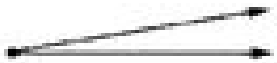

5. _____

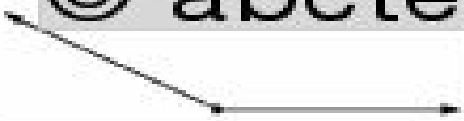

6. _____

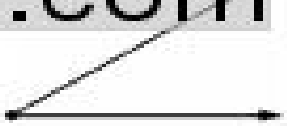

7. _____

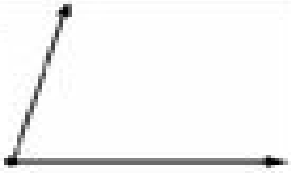

8. _____

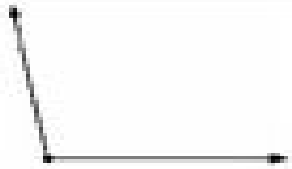

9. _____

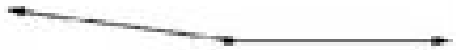

10. _____

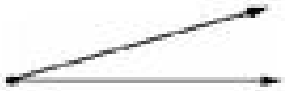

© abcteach.com

© 2010 abcteach.com