Name: _____

Liquid Measures

Directions: Fill in the measures for each cylinder.

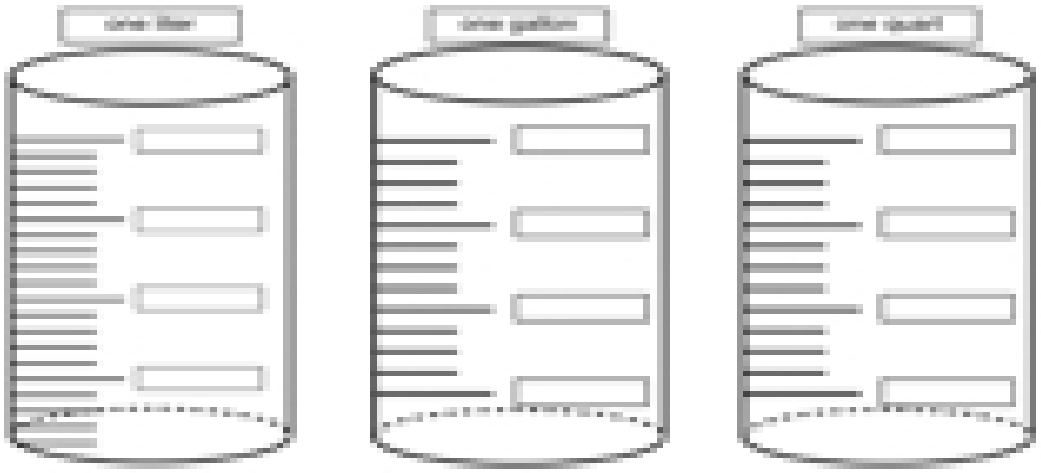

Directions: Fill in the liquid measurements for each cylinder.

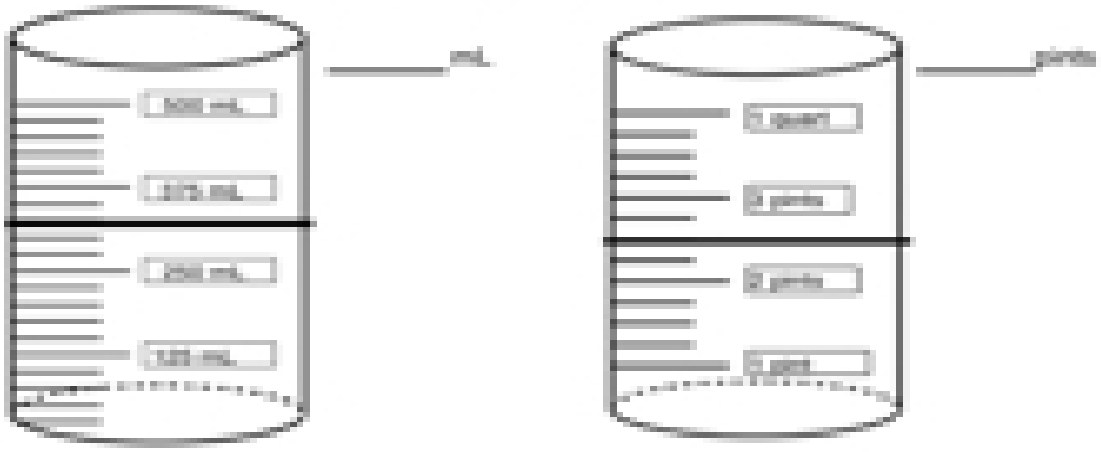

© www.HaveFunTeaching.com