Reading Analog Clocks (D)

Read each time and write it in the space under the clock.

1. 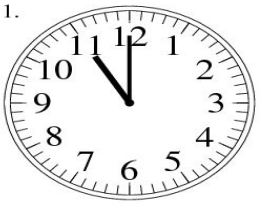

2. 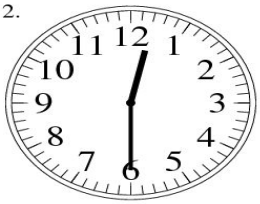

3. 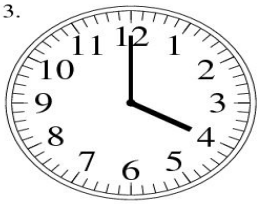

4. 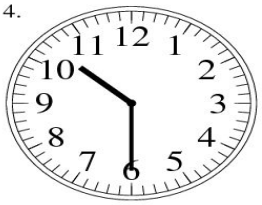

5. 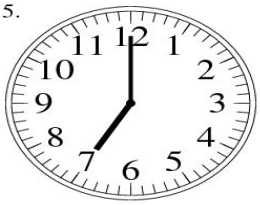

6. 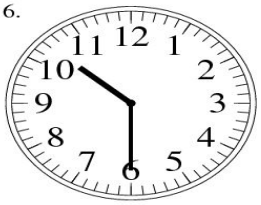

7. 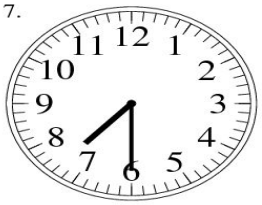

8. 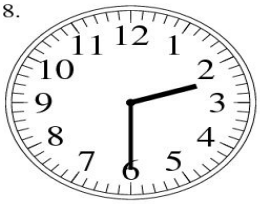

9. 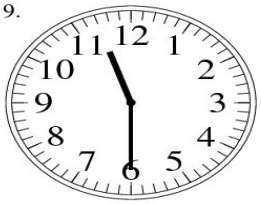

10. 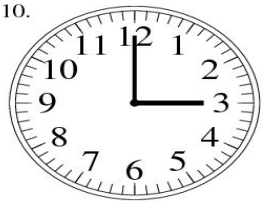

11. 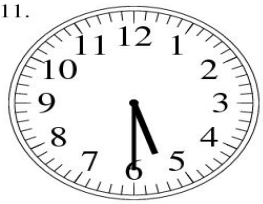

12. 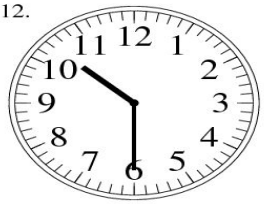