Name:_____

Picture Addition

Count, add and write the correct number in the box

1	+	1	=	
2	+	1	=	
4	+	4	=	
5	+	2	=	

Copyright www.myteachingstation.com