Name _____

2.NBT.2

B

Mitten Count

Count by 5's and fill in the blank mittens to continue the counting sequence.

85				105	
	120				140
145			160		
175				195	

© Lynn St. Louis, 2009