How Many Snowflakes?
Instructions: Count. Circle

1

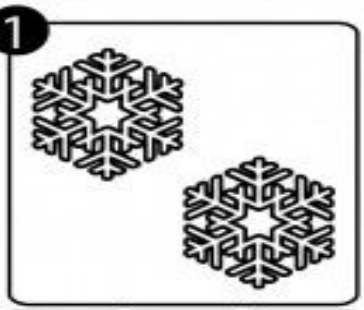

6	2	9

2

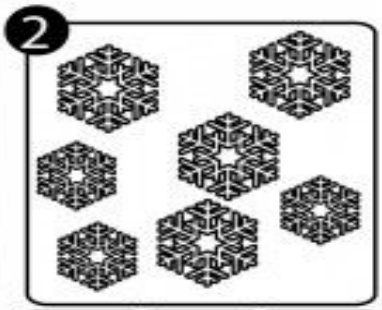

3	7	5

3

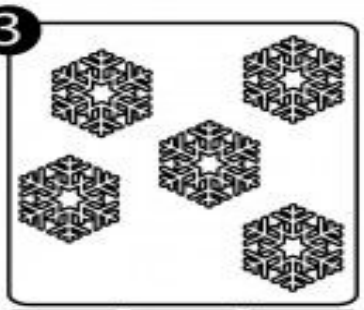

2	4	5

4

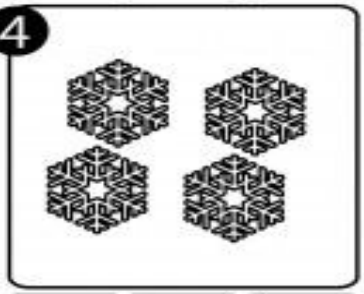

1	5	4

5

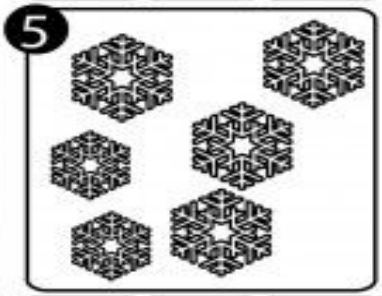

5	6	8

6

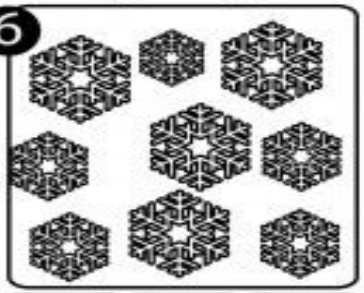

2	3	9

7

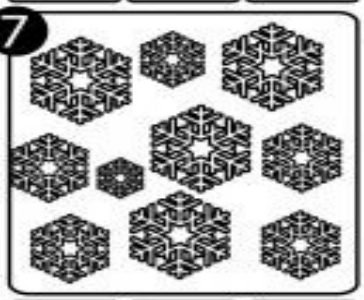

8	9	10

8

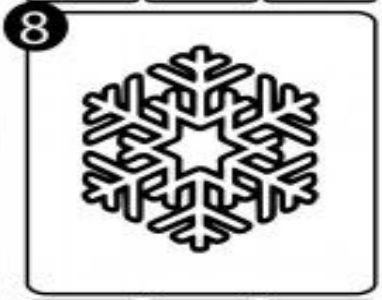

3	0	1

9

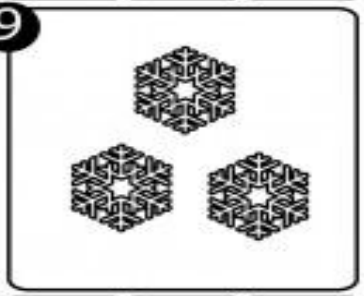

2	3	5