Tangram Polygon Challenge

Try making the polygons using different numbers of tangram pieces. Cross your findings on the chart below. Some solutions may not be possible.

# of Pieces →	1	2	3	4	5	6	7
Square							
Triangle							
Trapezoid							
Parallelogram							
Pentagon							

Created by Laura Candler – Teaching Resources – www.lauracandler.com