Directions: Calculate and write the elapsed time.

1. 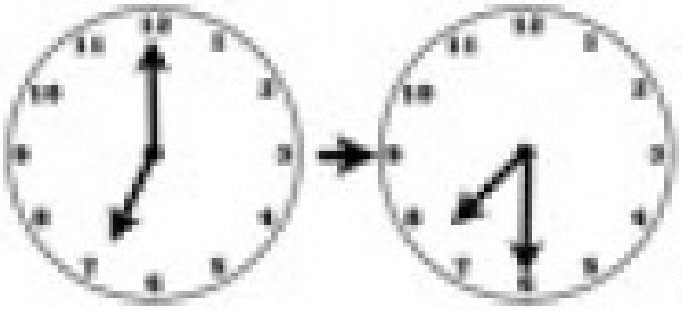

The Elapsed Time is:

2. 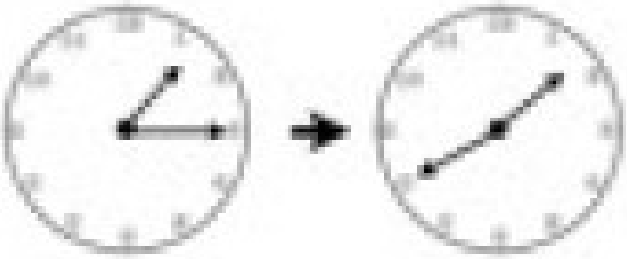

The Elapsed Time is:

3. 1:27 → 4:52

The Elapsed Time is:

4. Saturday, 4:59 p.m. → Sunday, 7:36 a.m.

The Elapsed Time is:

5. December 7, 1941 → August 15, 1945

The Elapsed Time is: