Multiplication Rows and Columns

Name: _____ Class: _____

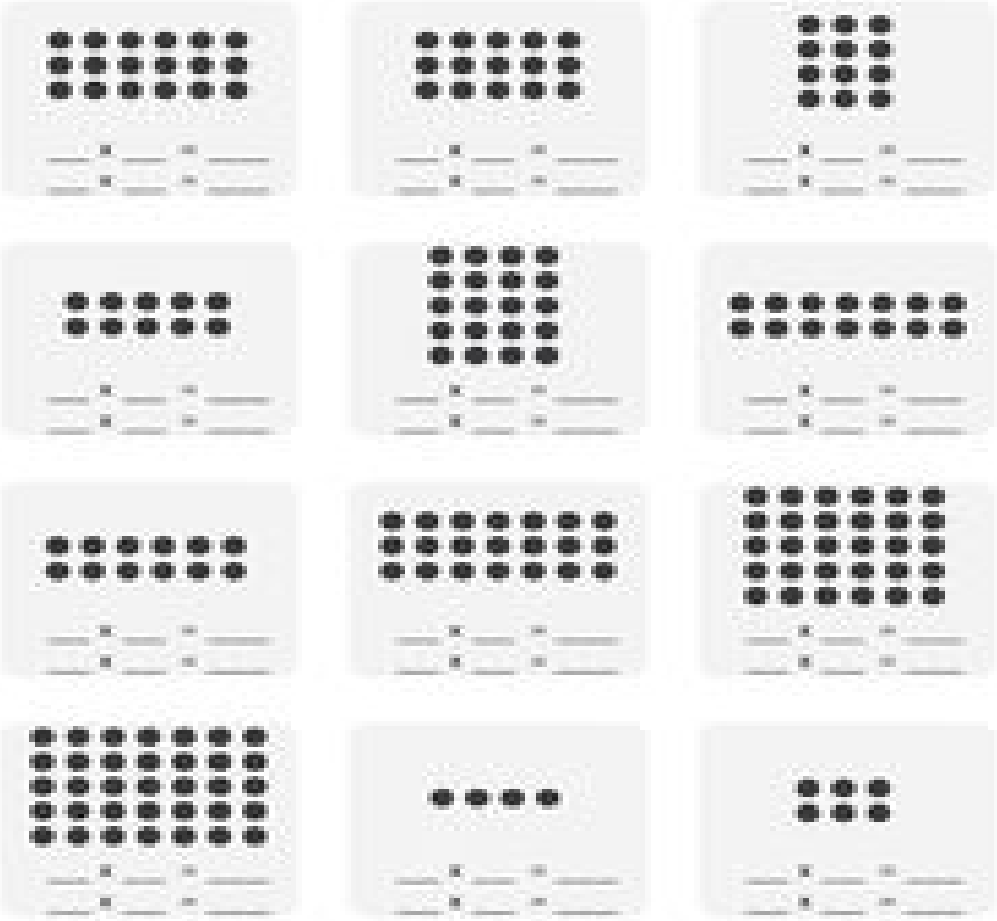

Write the multiplication sentences for the rows and columns.

copyright www.mathinenglish.com