Name:_____ Date:_____

Directions: Label the shape with its correct name, number of sides and number of vertices.

Shape Name	Sides	Vertices
_____		
_____		
_____		
_____		
_____		
_____		
_____		
_____		