Volume

Write the volume of each shape. Be sure to label each answer with cubic units.

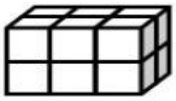

_____

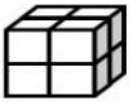

_____

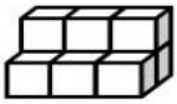

_____

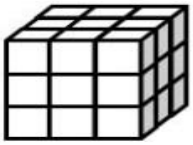

_____

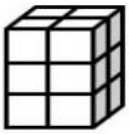

_____

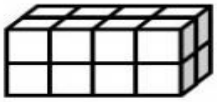

_____

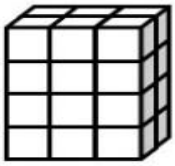

_____

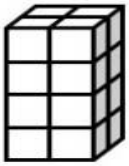

_____

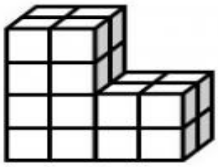

_____

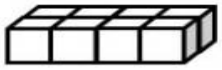

_____

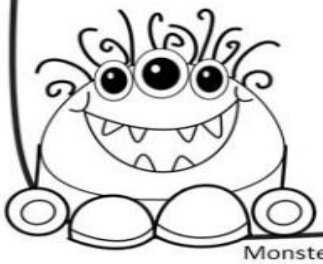

Color the figure with the greatest volume.

Monster by Krista Wallden

©Hooty's Homeroom