WORKSHEET - SIMILAR POLYGONS & TRIANGLES

Determine if each pair of triangles is similar. If they are similar, complete the similarity statement and state the method used to prove the similarity.

1)

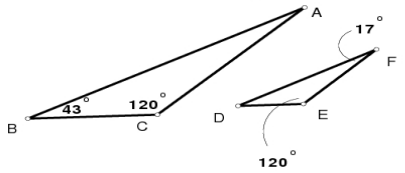

△ABC ~ △_____ by _____

2)

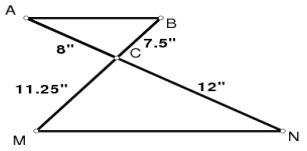

△ABC ~ △_____ by _____

3)

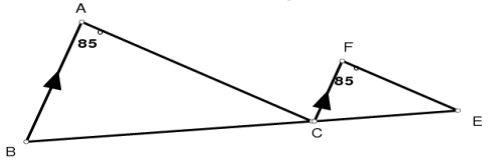

△ABC ~ △_____ by _____

4)

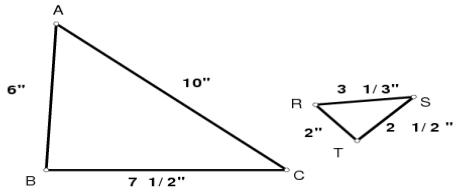

△ABC ~ △_____ by _____

5)

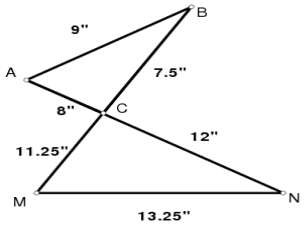

△ABC ~ △_____ by _____

6)

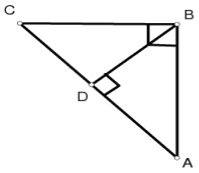

△ABC ~ △_____ by _____
△ABC ~ △_____ by _____

SOLVE EACH OF THE FOLLOWING. DRAW A DIAGRAM WHERE NEEDED.

7) A Tower casts a shadwo of 64 feet. A 6-foot tall pole near the tower casts a shadow 8 feet long. How tall is the tower?

8) A flag pole casts a shadow 3 meters long. A woman near the pole casts a shadow 0.75 meters long. The woman is 1.5 meters tall. How tall is the flag pole?