Name_____

CCSS 3.OA.3 Use multiplication and division within 100 to solve

Multiplication Arrays

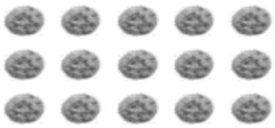

⇨ How many cookies are there? Circle the multiplication problem illustrated in the picture.

2 x 10=20 3 x 5=15

3 x 6=15 4 x 6=24

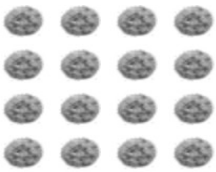

2 x 8=16 4 x 6=24

4 x 4=16 5 x 4=16

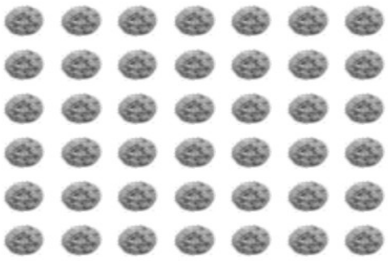

6 x 9=42 4 x 4=16

7 x 6=42 6 x 6=36

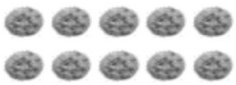

3 x 3=9 2 x 10=20

2 x 5=10 5 x 3=15

© Downloaded freely from www.theteachersguide.com