Name _____

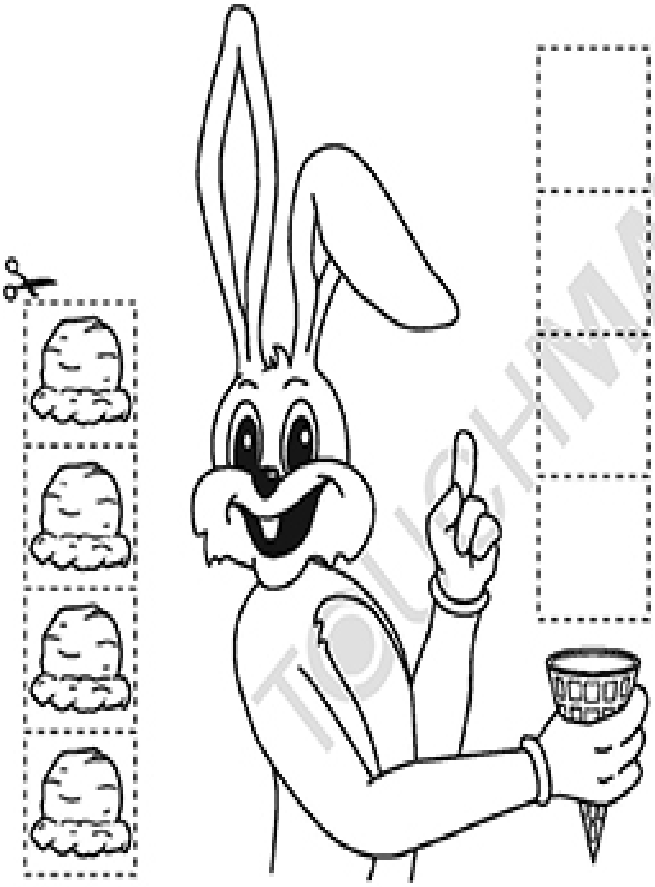

4 s. 3 s fall off. **Subtract** the s. How many s are **left**?

4 s

− 3

_____

TOUCHMATH®

© Touchmath Activity Pages
www.touchmath.com

Subtraction Word Problems with Touchpoints One Digits - Page 6 of 10
Subtraction