Name: _____ Date: _____

Geometric Shapes

Trace the shapes on the dotted line and write the number of corners and sides they have.

Shape Name	Shape	Number of sides	Number of corners
Circle			
Square			
Triangle			
Rectangle			
Polygon			