3D SHAPES

Name: _____ Date: _____

Write the name and how many faces, edges, and vertices there are for each shape.

Shape	Name	Faces	Edges	Vertices
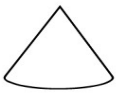				
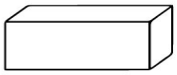				
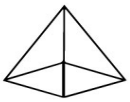				
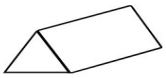				
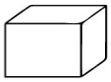				
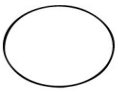				
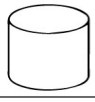				