Name: _____ Class: _____ Roll No: _____ Date: _____

Chapter : Forces, inertia and energy

In each of the examples below, decide which type of force is being used.

Forces : pushes, pulls or twists

Examples	Type of Force
(a) Turning a lock 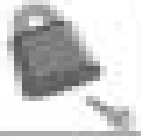	
(b) Horse and cart moving 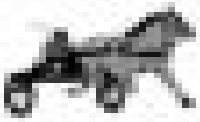	
(c) The wind making a kite fly 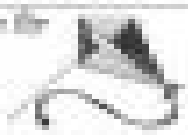	
(d) Applying the brakes to stop a car 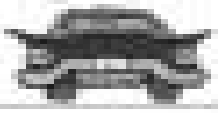	
(e) Tightening a screw 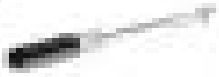	
(f) Turning a page 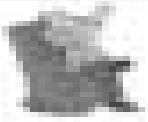	
(g) A person rolling the grass 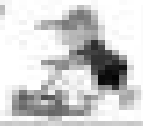	