Name:_____

Domino Missing Addend

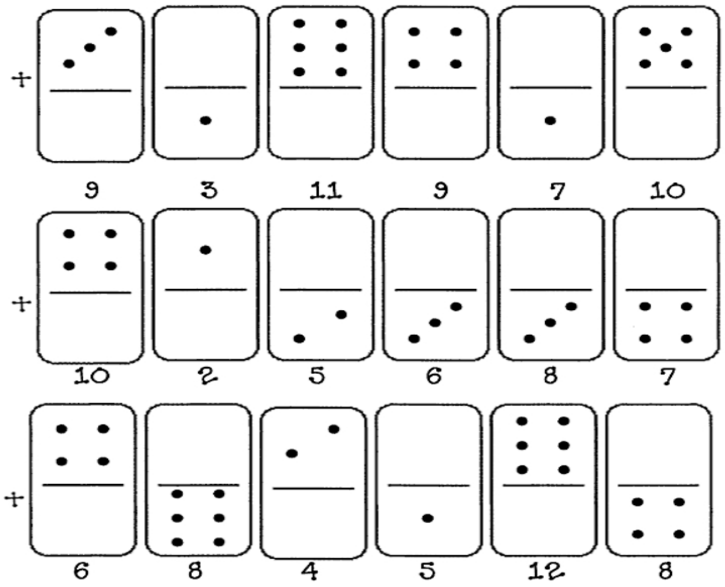

Directions: Find a domino that that solves each sum. Draw the missing dots. Don't use the same domino twice.