Name: _____

Directions: Count the dots on each die. Write the number under the die. Add the number. Write the answer.

1 2 + 4 = 6	2 3 + 1 = ___	3 6 + 1 = ___
4 ___ + ___ = ___	5 ___ + ___ = ___	6 ___ + ___ = ___
7 ___ + ___ = ___	8 ___ + ___ = ___	9 ___ + ___ = ___
10 ___ + ___ = ___	11 ___ + ___ = ___	12 ___ + ___ = ___