Name:_____ Date: _____

Volume Unit Cubes

Find the length, width and height of the rectangular prism.
Then find the volume.

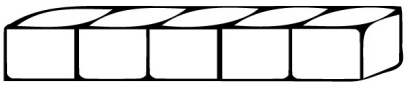	L: W: H: V:	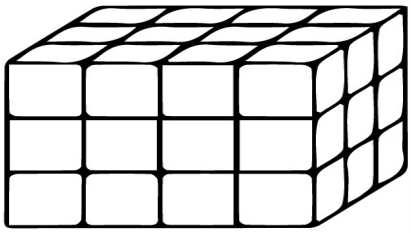	L: W: H: V:
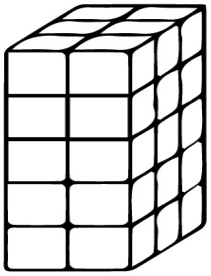	L: W: H: V:	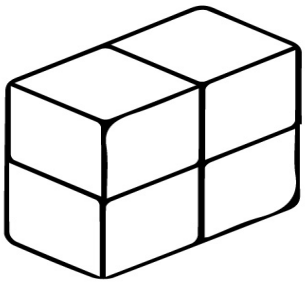	L: W: H: V:
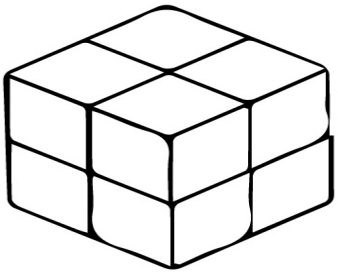	L: W: H: V:	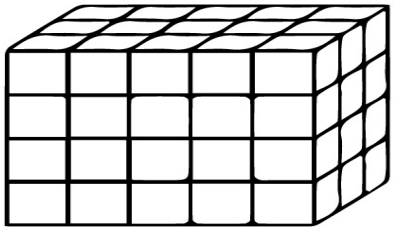	L: W: H: V: