Name _____

B

ten frames

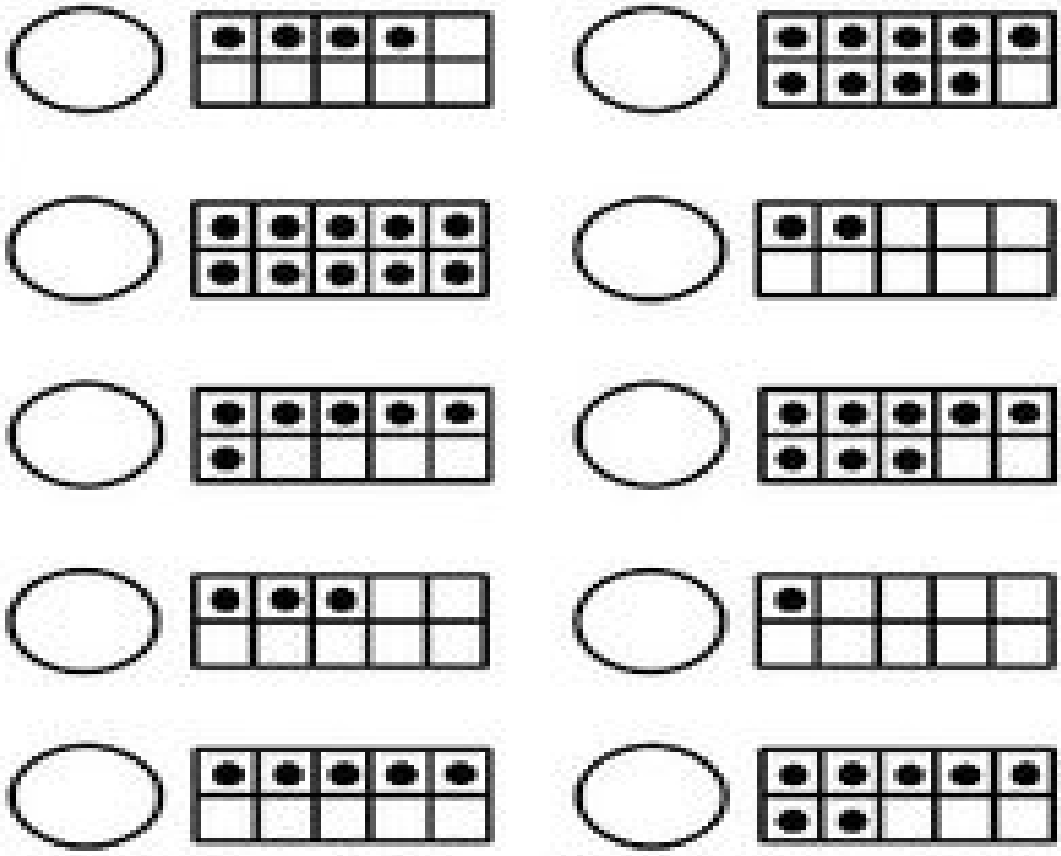

Write the number for each ten frame.

This was: Easy Just Right Hard
(Circle one)