Name: _____

Can you tell the time to the nearest 5 minutes?
Worksheet 8

1 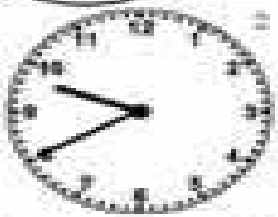

2 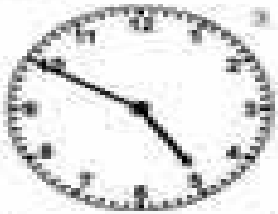

3 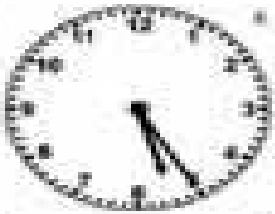

4 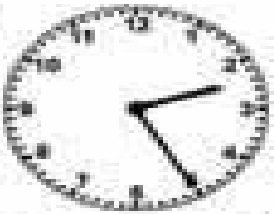

5 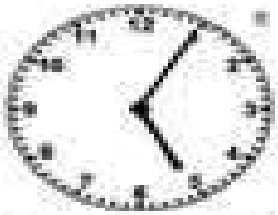

6 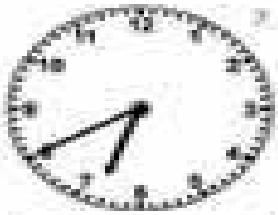

7 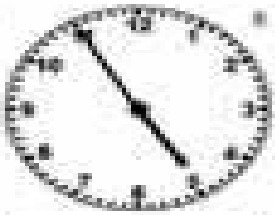

8 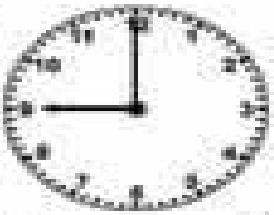

9 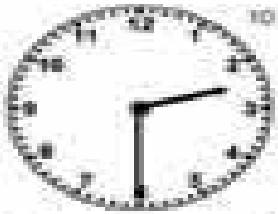

10 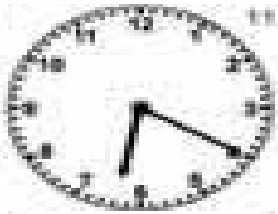

11 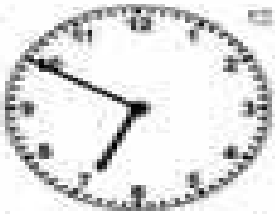

12 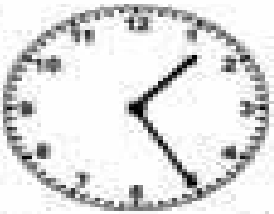