Name : _____ Score : _____

Teacher : _____ Date : _____

Using Similar Polygons

Each polygon pair is similar. Find the missing side length.

1)

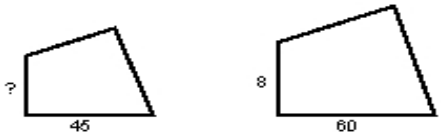

_____

2)

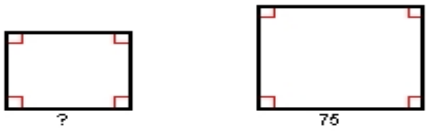

Scale Factor of Left to Right: 3 : 5 _____

3)

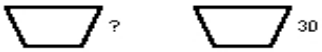

Scale Factor of Left to Right: 1 : 3 _____

4)

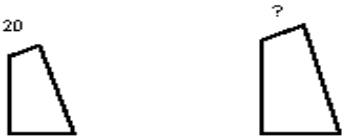

Scale Factor of Left to Right: 5 : 6 _____

Given each polygon pair is similar, find x.

5)

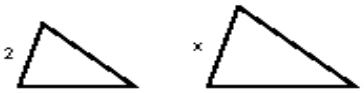

Scale Factor of Left to Right: 1 : 4 _____

6)

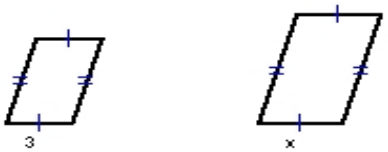

Scale Factor of Left to Right: 1 : 6 _____

7)

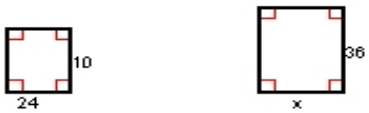

_____

8)

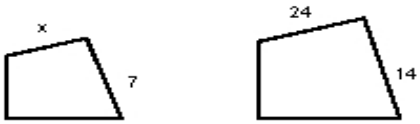

_____

Math-Aids.Com