Name _____

Be a Clock Wizard: Worksheet 1

Find the time for each clock:

1. 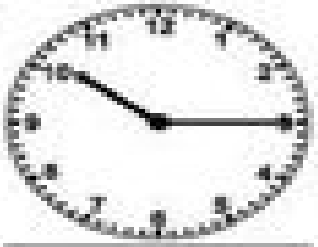

2. 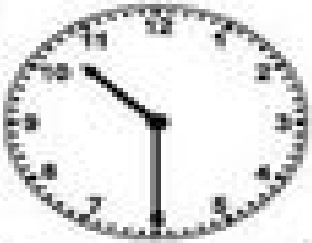

3. 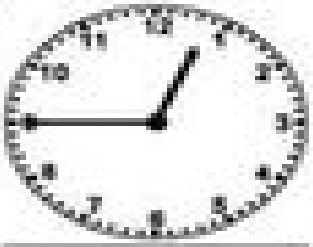

4. 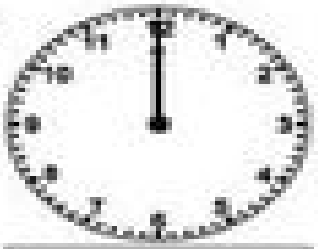

5. 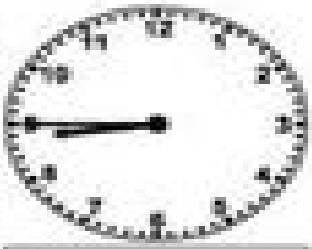

6. 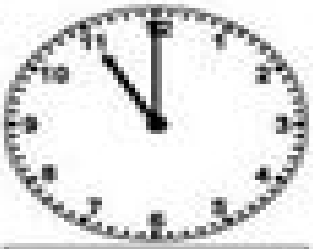

7. 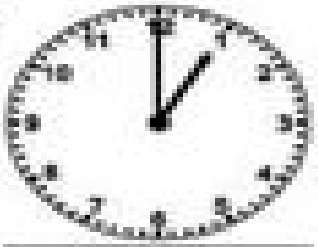

8. 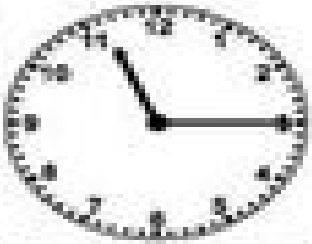

9. 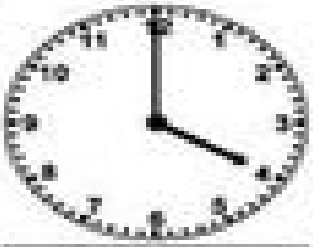