Name _____

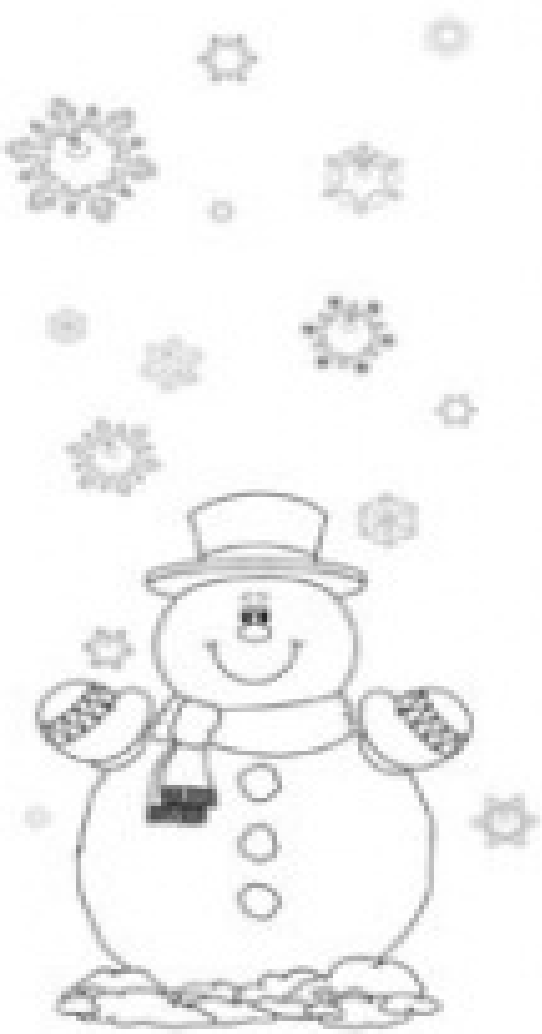

Use the counters to add. Write the answer in the snowflake.

0 + 2 =

1 + 2 =

3 + 1 =

2 + 2 =

1 + 1 =

0 + 1 =